Recuerden que las actividades propuestas se realizan en el cuaderno dentro de la jornada escolar y en casa se repasa y firma lo realizado en clase.

Materiales necesarios: cuaderno, libro, dictionary, cartuchera.

November 20

Read pages 8, 9, 10, 11 book.

Nutrition involves (Draw the picture) page 8

Complete the information …

*The first step is called eating or ____.

*The third step the blood _____.

Check what you know (page 9)

Write in your notebook parte one.

Definition cell: _____

Characteristics of cells are: ____.

What happens during the process of nutrition?

Vocabulary page 11:

November 21

EVALUATION 1

Read pages 12-13-14-16-17 book

Living things and their characteristics .Write the characteristics.

Nonliving things and the characteristics. Write the characteristics.

Classify the living things:

Write the vocabulary page 12.

Definitions: carnivores, herbivores, omnivores, seed eaters, plants, photosynthesis, food chain.

Draw the mental map page 16.

November 22

Read pages 18-20-46-47-48 book/ dictionary pages 48, 49.

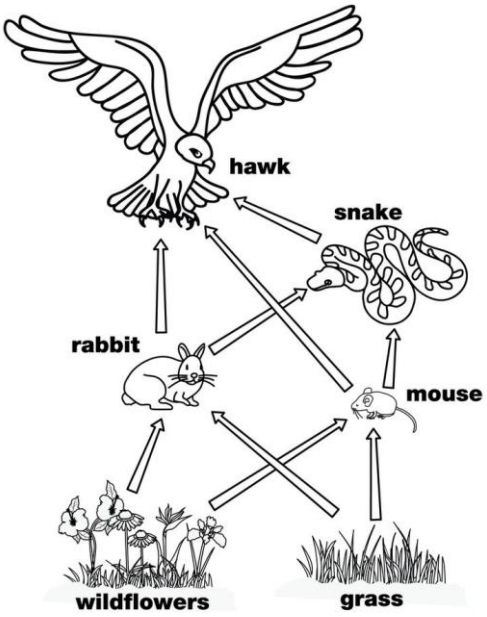

Food chain the mental map page 19 (copy)

Unit evaluation page 20 parts 1 , 2 and 3 .

Food Pyramid is ...(Page 47 book)

Classify the foods into the food groups: corn, onion, banana, fish, yogurt, donut, cereal, canola oil, meat.

NOVEMBER 23

EVALUATION 2

Read pages 48-50-51-52-53 book.

Complete the chart

Cheese, juice, beans, lettuce, kiwi, olive oil, chicken, ice cream, rice.

Name of food	Grains	Veggies	Fruit	Milk	Meat and beans	oils

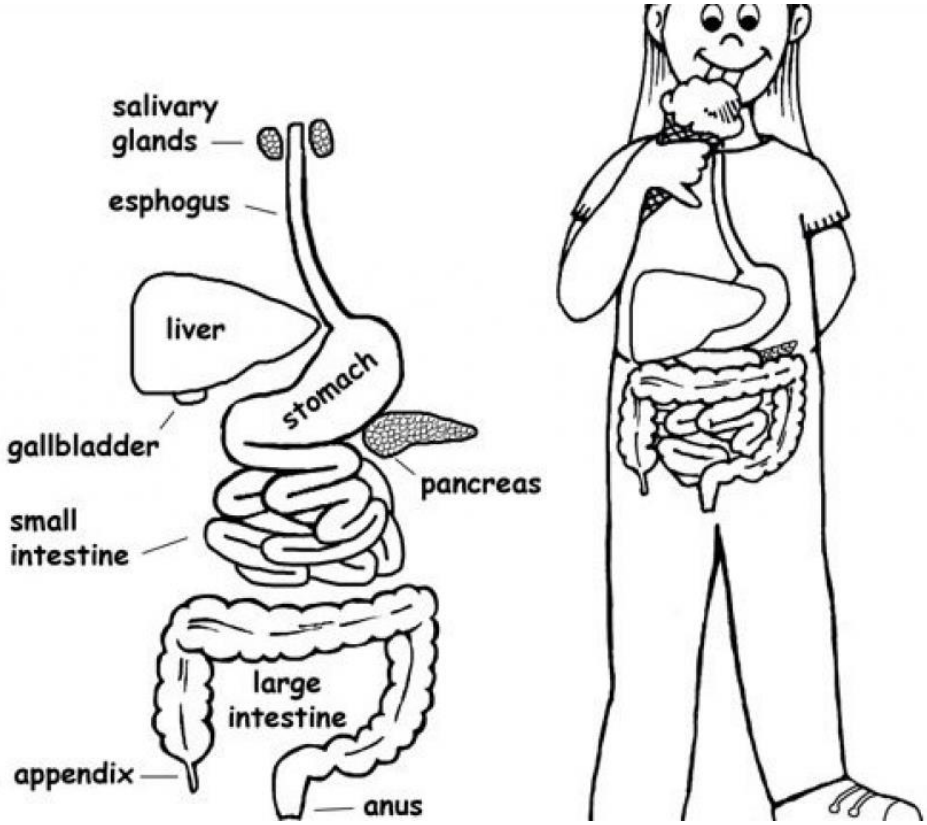

The digestive system Complete the information page 50 (listen)

*In your mouth, your teeth_____...

*When you …

*The___ mixes the pieces of granola bar…

*The _____from this soupy liquid pass..

*The parts of the food that your body…

November 24

Read pages 54-55-56-58-59-72.

The human systems are: the mental map page 59

Physical Science

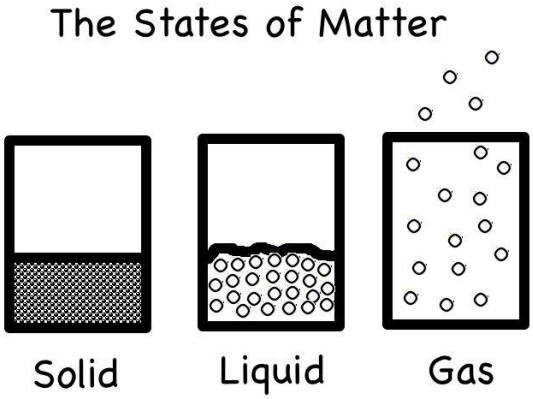

Definition matter, solid, liquid, gas.

Classify the object: air in the balloon, boy, pencil, river, water, cloud, ruler, helium, dog, oxygen.

Solid	Liquid	gas

Properties of matter (the mental map) page 72.

NOVEMBER 27

EVALUATION 3

Read pages 73, 74, 76, 77

Properties of matter

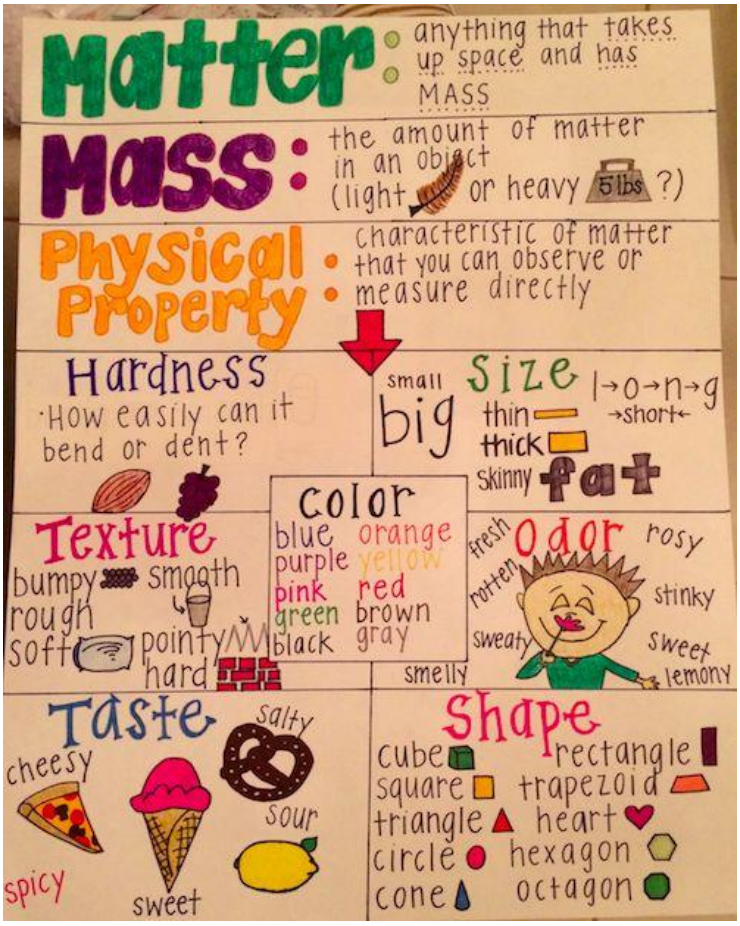

Classify the object according to the properties.

Flower, strawberry, butterfly, paper, house.

General properties of matter

Complete the information

*Mass is ----------

*Volumen is --------

*Temperature is----------

*A balance is--------

* A measuring cylinder is ------

*thermometer is------

*Energy is-------

The mental map page 76

NOVEMBER 28

Read pages 77-78-80

Different forms of energy

Activities 1, 2, 3 page 80

EARTH SCIENCE

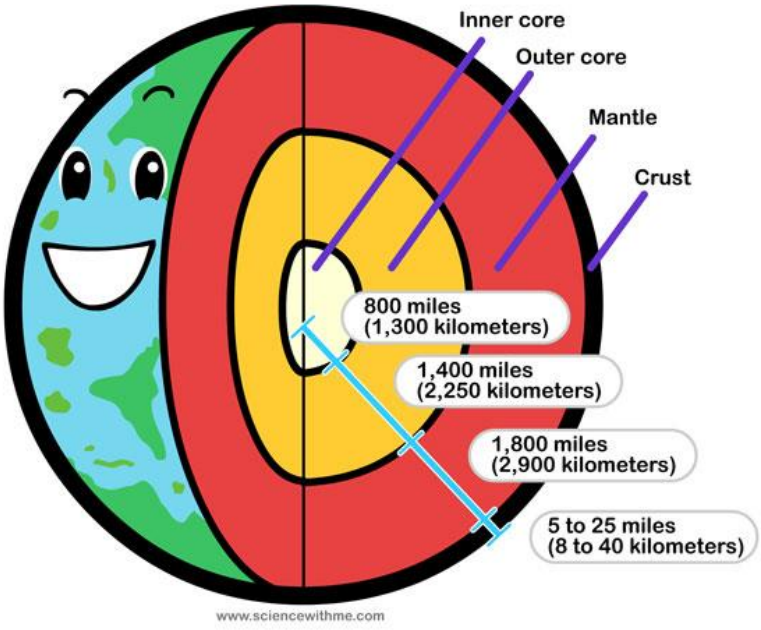

Read pages 98-99-100

Complete the chart

	Definition	Characteristics	picture
Moon			
Sun			
Earth			

<u>NOVEMBER 29</u>

EVALUATION 4

Read pages 102-103-104-107-108-109

Weather	Climate
Describes the condition of the air outdoors at a certain place and time.	Average weather conditions of a region year after year
It rained 3 days last week in Nashville, Tennessee.	Texas has long, hot summers.
Yesterday, it was cold and rainy in St. Paul Minnesota.	The Gobi desert gets an average of 7.6 inches of rainfall a year.
It was 85° yesterday in Albany, New York.	It is usually cold in February.
There is a 5 mph wind from the North right now.	The rainy season is from March-June every year.

Complete and draw the atmosphere spheres.

The atmosphere is divided into five layers.